15. Przyjrzyj się ilustracjom. Jakie liczby należy wpisać w kratki, aby działania były prawdziwe?

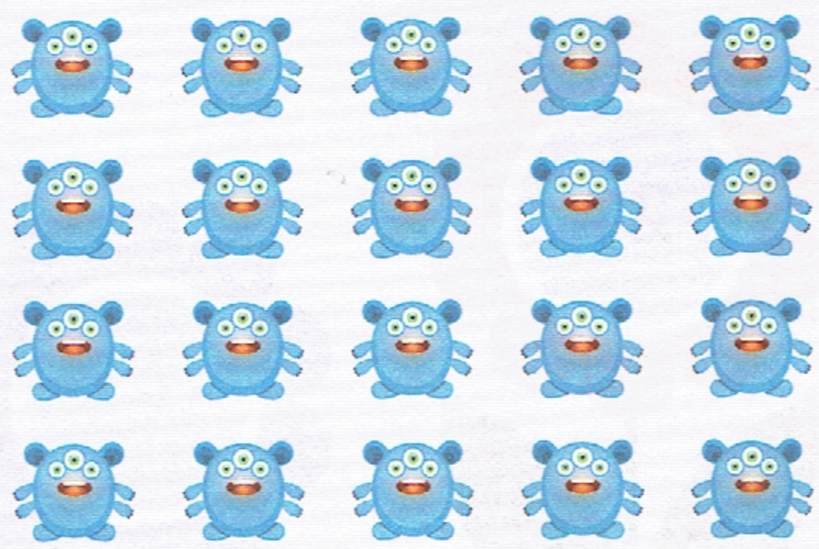

$5 \cdot \square = 20$

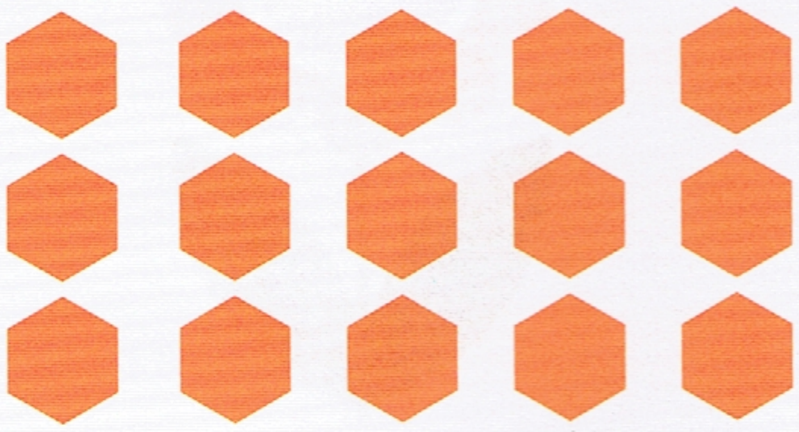

$\square \cdot 3 = 15$

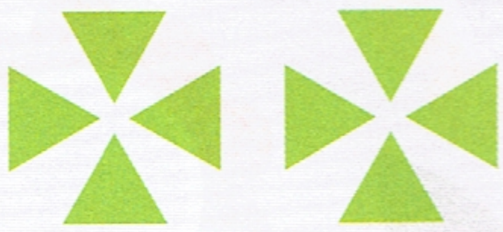

$2 \cdot \square = 8$

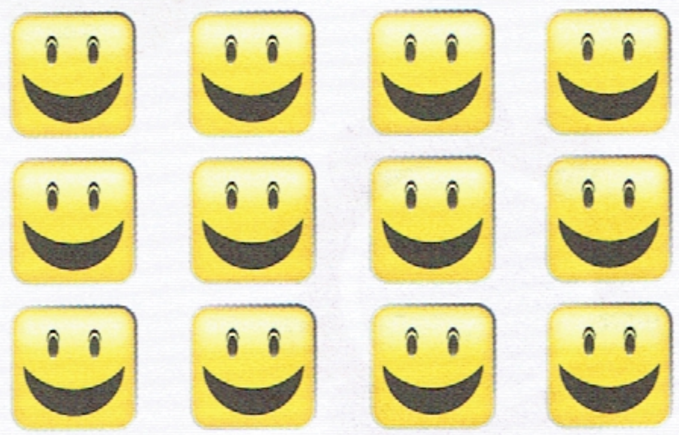

$3 \cdot \square = 12$

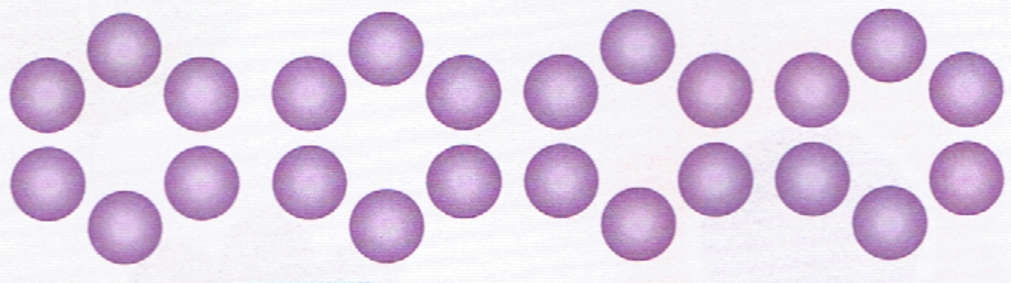

$\square \cdot 6 = 24$

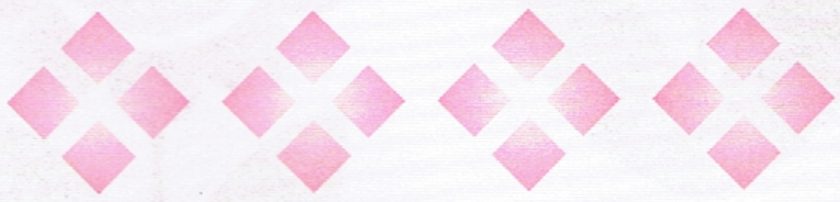

$4 \cdot \square = 16$