5.

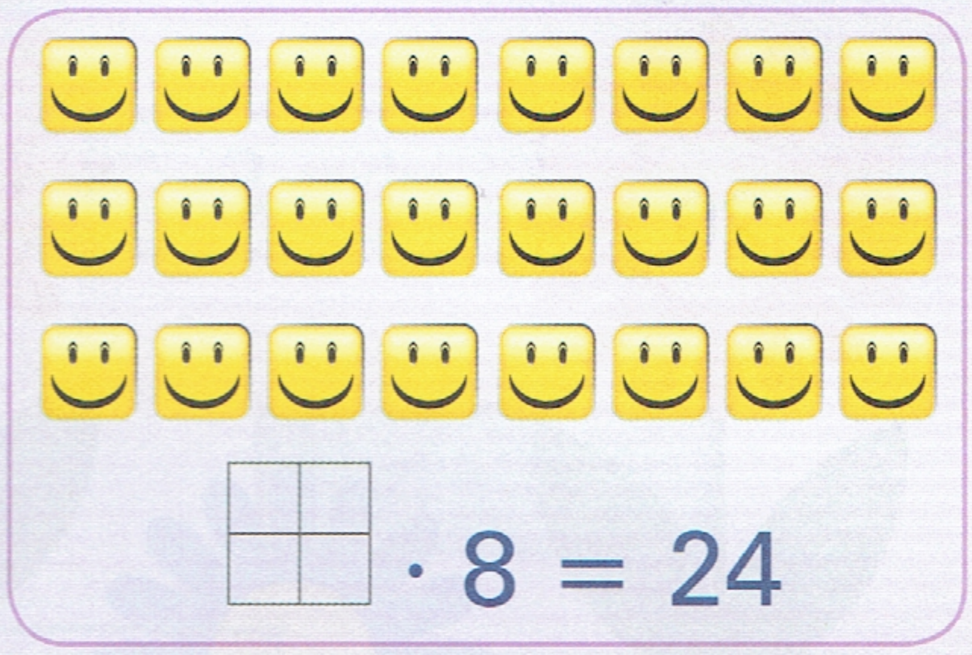

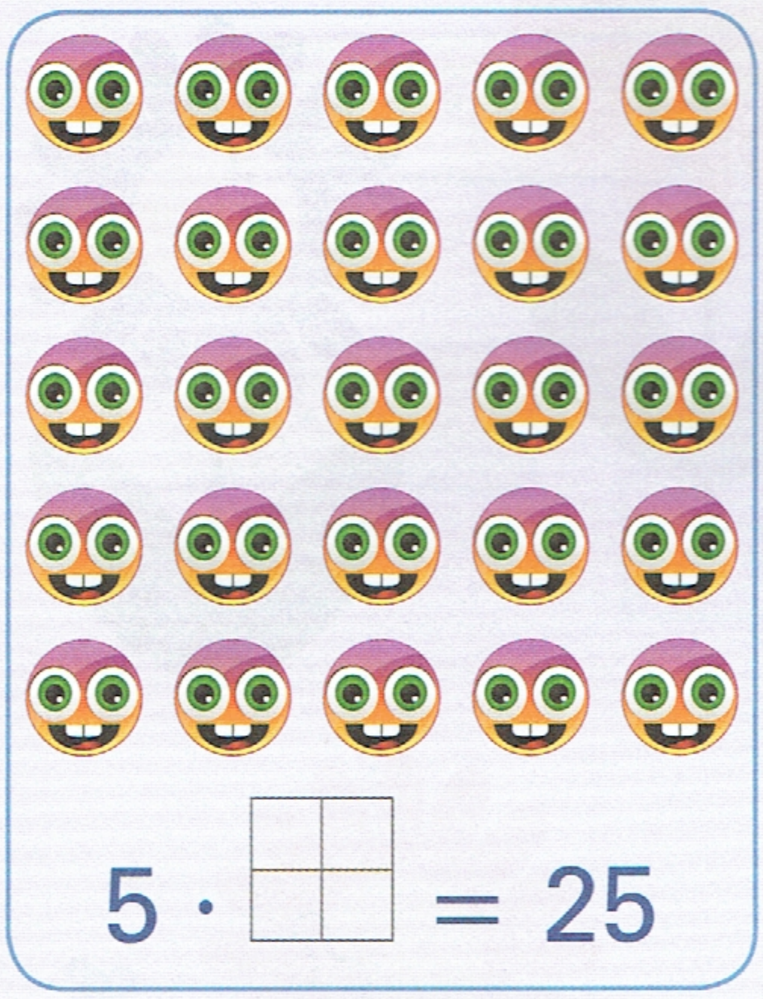

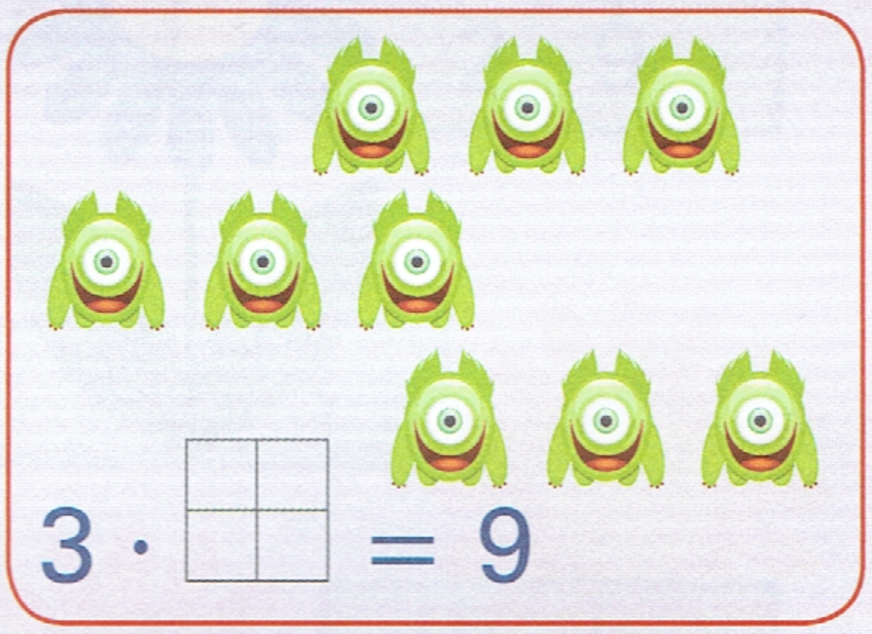

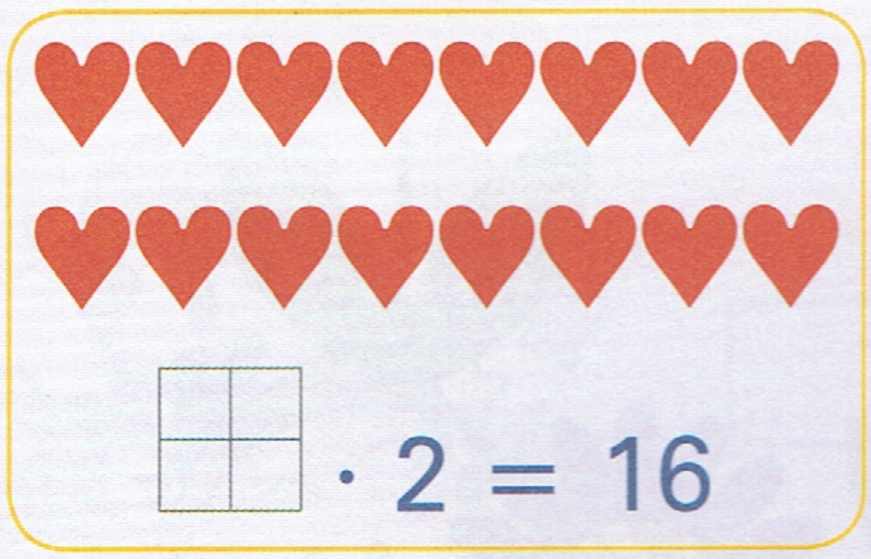

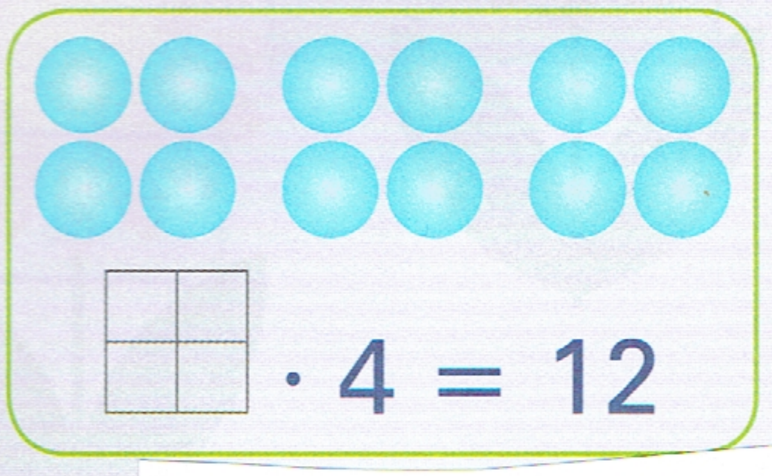

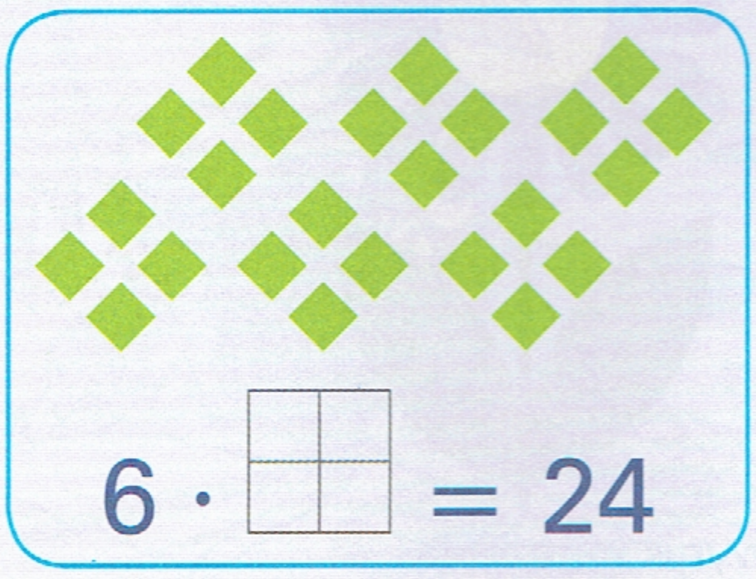

Przyjrzyj się ilustracjom. Jakie liczby należy wpisać w kratki, aby działania były prawdziwe?